MatteLiST

Hvilken figur?

Kvadrat 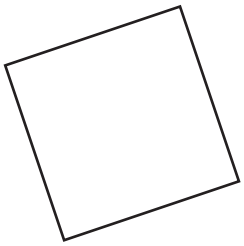	Likesidet trekant 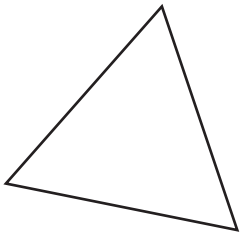
Likebeint trekant 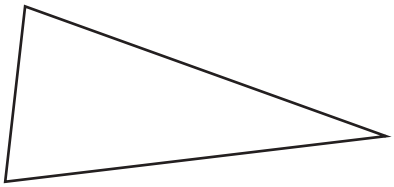	Rettvinklet likebeint trekant 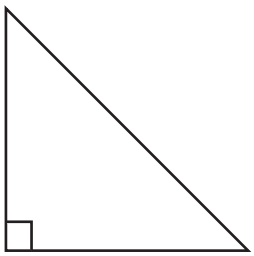
Ulikesidet trekant 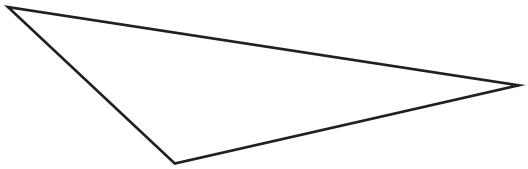	Rettvinklet ulikesidet trekant 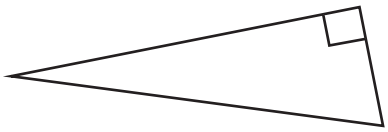
Regulær sekskant 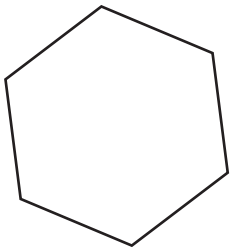	Regulær femkant 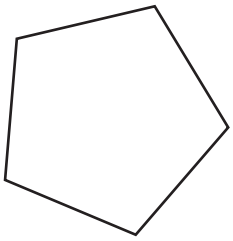

MatteLiST

Hvilken figur?

Trapes 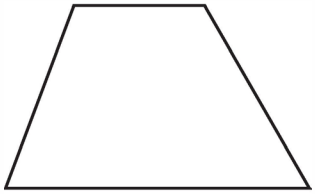	Rombe 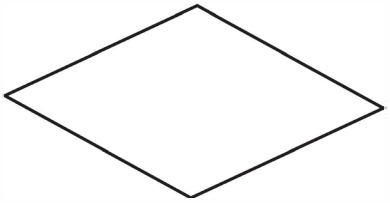
Parallellogram 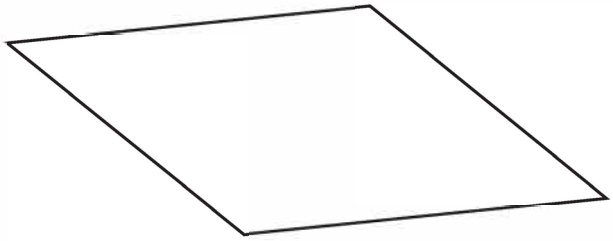	Regulær åttekant 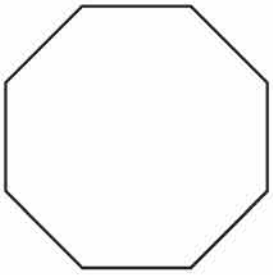
Femarmet stjerne 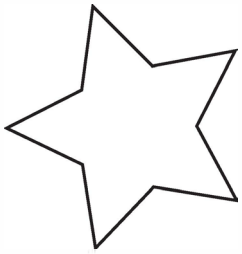	Sekskant 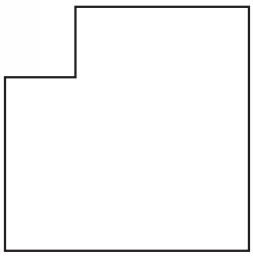
Rektangel 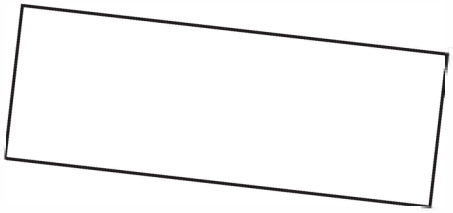	12-kant - Kryss 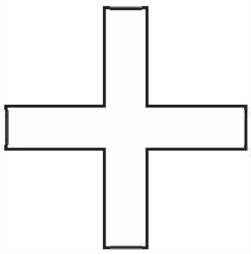

MatteLiST

Hvilken figur?

Tre parallelle linjer 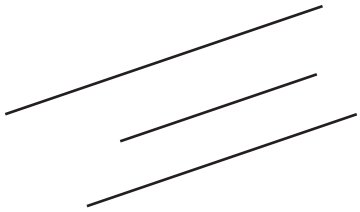	Vinkelrette linjer 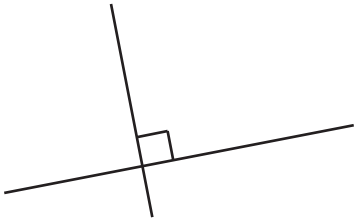
Halvsirkel 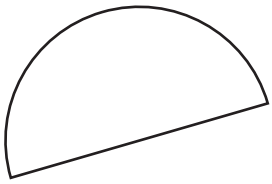	Sirkel 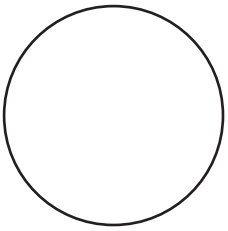
Stump vinkel 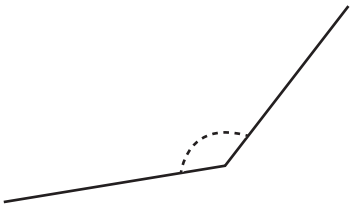	Spiss vinkel 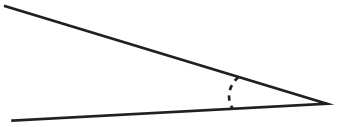
Vinkel mellom 180 og 360 grader 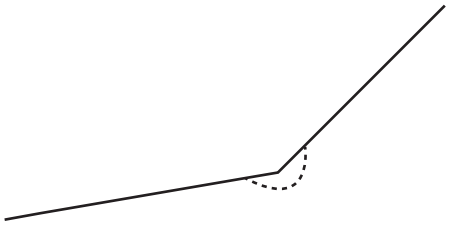	Rett vinkel 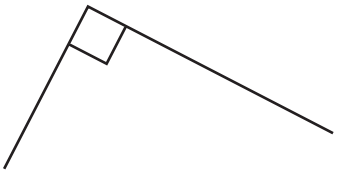

nrich enriching mathematics
UNIVERSITY OF CAMBRIDGE
MATEMATIKKSENTERET Nasjonalt senter for matematikk i opplæringen
NTNU